Theory of Music Grade 1

November 2008

TRINITY GUILDHALL

Your full name (as on appointment slip). Please use BLOCK CAPITALS.

_____

Your signature _____

Registration number _____

Centre _____

Instructions to Candidates

1. The time allowed for answering this paper is **two (2) hours**.
2. Fill in your name and the registration number printed on your appointment slip in the appropriate spaces on this paper, and on any other sheets that you use.
3. **Do not open this paper until you are told to do so.**
4. This paper contains **six (6) sections** and you should answer all of them.
5. Read each question carefully before answering it. Your answers must be written legibly in the spaces provided.
6. You are reminded that you are bound by the regulations for written examinations displayed at the examination centre and listed on page 5 of the current edition of the written examinations syllabus. In particular, you are reminded that you are not allowed to bring books, music or papers into the examination room. Bags must be left at the back of the room under the supervision of the invigilator.
7. If you leave the examination room you will not be allowed to return.

Examiner's use only:

1	
2	
3	
4	
5	
6	
Total	

Boxes for examiner's use only

Section 1 (20 marks)

Put a tick (✓) in the box next to the correct answer.

Example

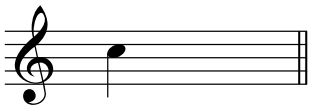

Name this note:

A ☐ D ☐ C ☑

This shows that you think **C** is the correct answer.

1.

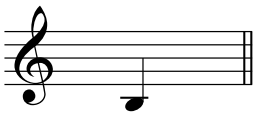

1 Name this note:

D ☐ Middle C ☐ B ☐

1.

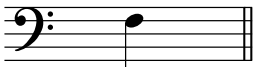

2 Name this note:

F ☐ G ☐ D ☐

1.

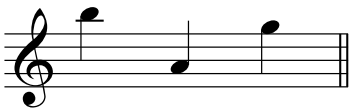

3 Name the notes to find the hidden word:

BEG ☐ BAG ☐ BAD ☐

1.4 How many crotchet beats are there in a dotted minim? 2 ☐ 3 ☐ 4 ☐

1.

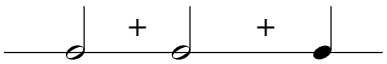

5 Add the total number of crotchet beats in these note values.

_____ =

3 ☐ 5 ☐ 6 ☐

Put a tick (✓) in the box next to the correct answer.

Boxes for examiner's use only

1.

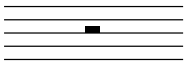

6 For how many crotchet beats does this rest last?

1 ☐ 2 ☐ 4 ☐

1.

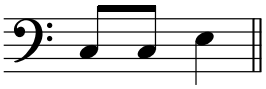

7 Which is the correct time signature?

$\frac{3}{4}$ ☐ $\frac{2}{4}$ ☐ C ☐

1.

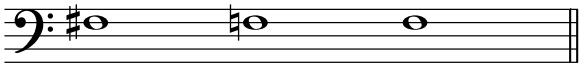

8 To return the last note to the pitch of the first note, which accidental would you put just before it?

♭ ☐ ♮ ☐ ♯ ☐

1.

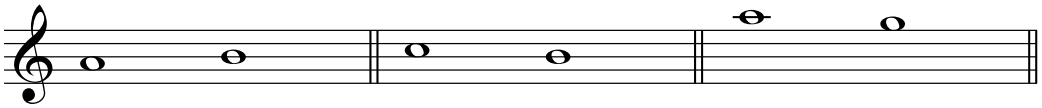

9 Which pair of notes has a distance of a semitone between them?

A and B ☐ C and B ☐ A and G ☐

1.10 Which note is the tonic in the key of G major? F ☐ C ☐ G ☐

1.

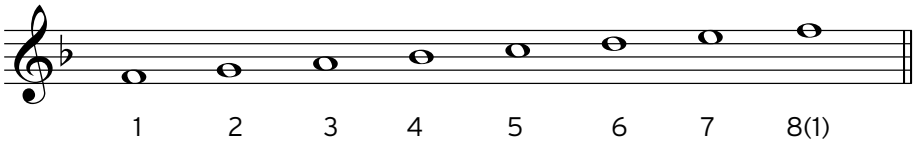

11 Here is the scale of F major. Where are the semitones?

Between the 1st & 2nd and 5th & 6th degrees ☐

Between the 3rd & 4th and 7th & 8th degrees ☐

Between the 3rd & 4th and 5th & 6th degrees ☐

1.

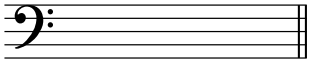

12 Which major key has the following key signature?

G major ☐ C major ☐ F major ☐

Put a tick (✓) in the box next to the correct answer.

Boxes for examiner's use only

1.

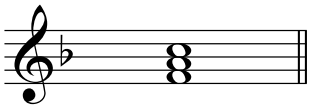

13 Which symbol does **not** fit with this tonic triad?

C ☐ I ☐ F ☐

1.

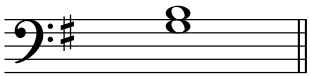

14 Which note needs to be added to make a tonic triad in the key of G major?

Middle C ☐ B ☐ D ☐

1.

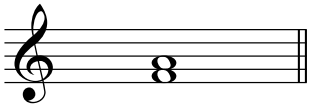

15 Name this interval:

3rd ☐ 2nd ☐ 4th ☐

1.

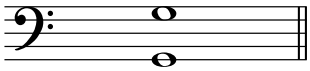

16 Name this interval:

5th ☐ Octave ☐ Unison ☐

1.17 A dot after a note means:

that it should be played staccato ☐
play with an accent ☐
that half its value again is added to its length ☐

1.18 Which notes would you find in the tonic triad in the key of F major?

FAF ☐ FGA ☐ FAC ☐

1.19 What does mean?

Getting gradually softer ☐
Getting gradually louder ☐
Play the notes smoothly ☐

1.20 What does **Allegro** mean?

At a walking pace ☐ At a moderate pace ☐ Fast ☐

Boxes for examiner's use only

Section 2 (20 marks)

Write the following, using key signatures.

2.

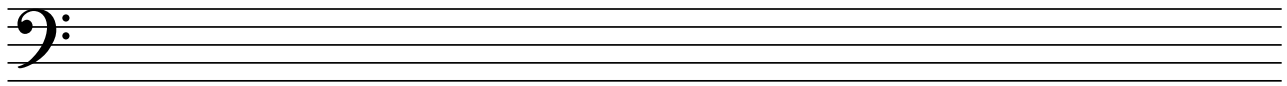

1 A one-octave G major scale in semibreves going down. Mark the semitones with a bracket (∧ or ∨) and an **S** for semitone.

2.

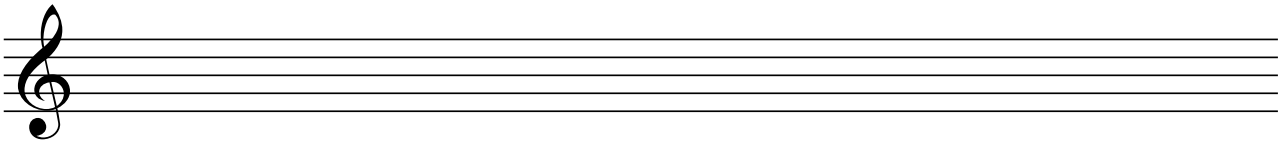

2 A one-octave arpeggio of C major in semibreves going up then down.

Section 3 (15 marks)

3.

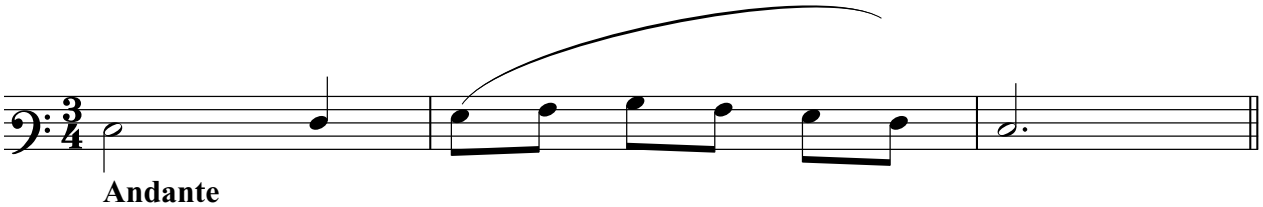

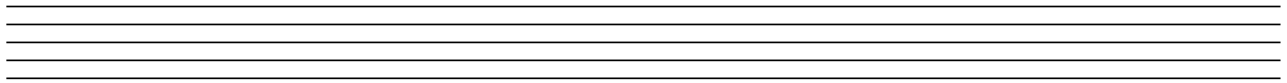

1 Circle five different mistakes in the following music, then write it out correctly.

Section 4 (15 marks)

4.

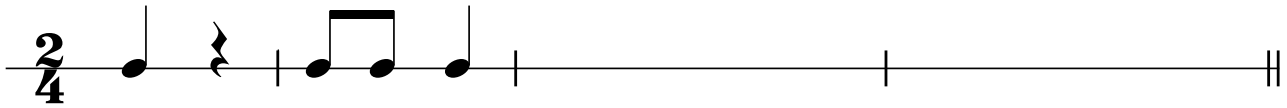

1 Answer the following rhythm.

Section 5 (10 marks)

5.

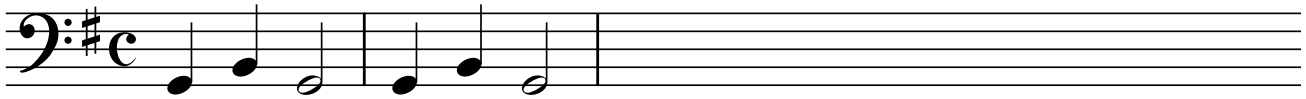

1 Here is an ostinato. Write two more repeats of the pattern.

Section 6 (20 marks)

Boxes for examiner's use only

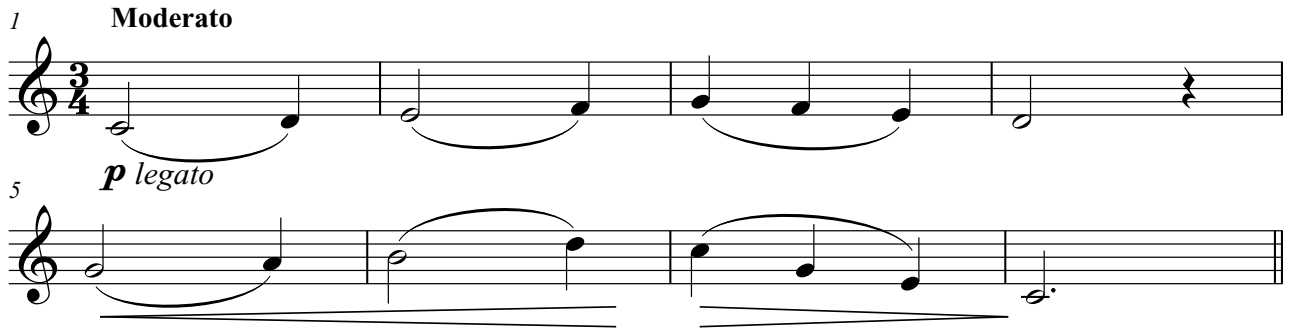

Look at the following piece and answer the questions below.

6.1 In which major key is this piece? _____

6.2 Write a chord symbol above the last note of this piece to show that the tonic triad should accompany it.

6.3 The rest in bar 4 lasts for how many crotchet beats? _____

6.4 Circle the one-octave arpeggio hidden in this piece.

6.5 Does the arpeggio go up or down? _____

6.6 In how many bars can you see the rhythm 𝅗𝅥 𝅘𝅥 ? _____

6.7 What does the curved line below the crotchets in bar 3 mean? _____

_____

6.8 What does *legato* mean? _____

6.9 What does **Moderato** mean? _____

6.

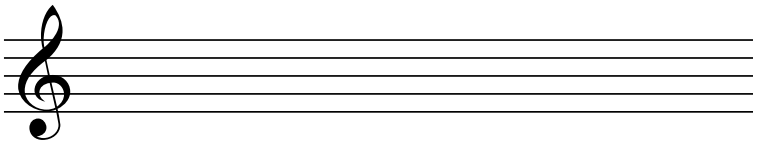

10 Write the lowest and highest notes in this piece as crotchets.